Sprawdzian 2 – edukacja matematyczna – rząd 1

……

1.

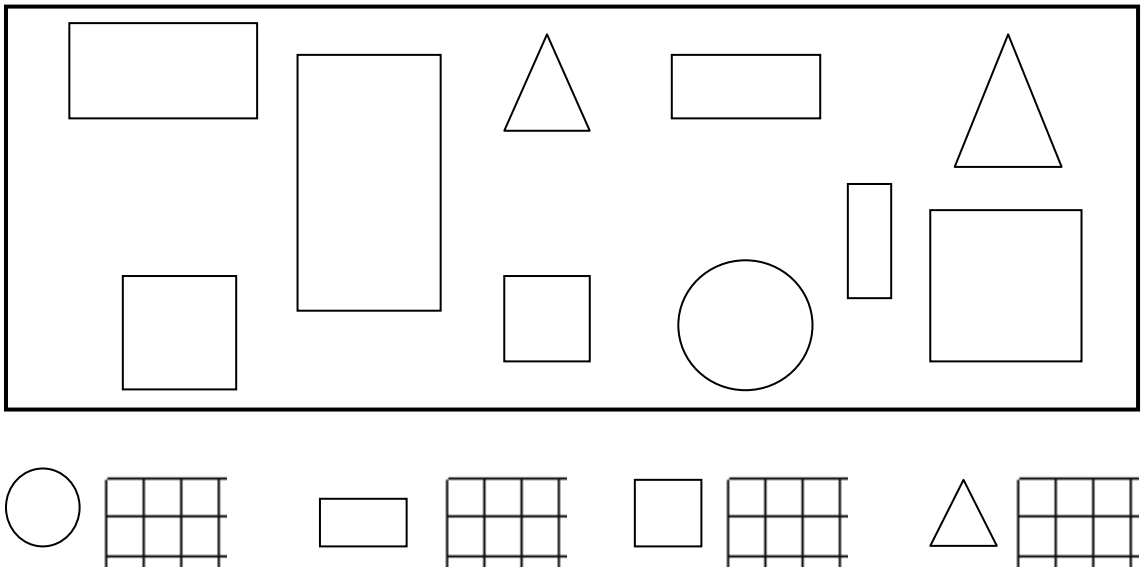

Policz figury geometryczne i wpisz odpowiednie liczby w kratkach.

2.

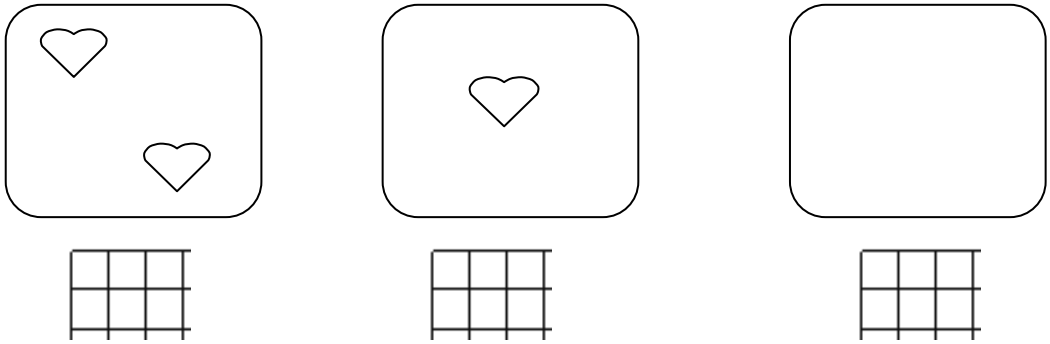

Dorysuj w każdej ramce 2 serca. Policz serca i wpisz liczby w ramkach.

3.

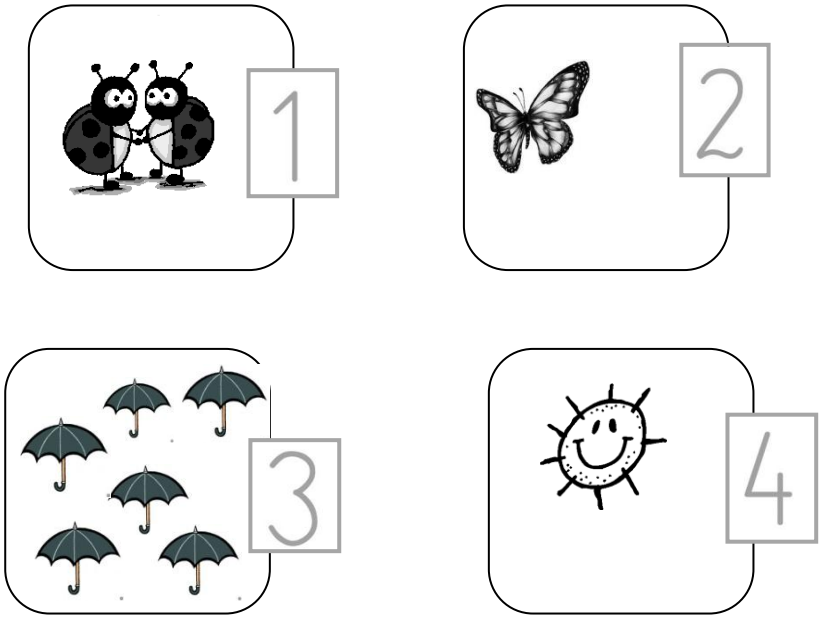

Dorysuj lub skreśl tyle elementów, aby było ich tyle, ile pokazują liczby.

4.

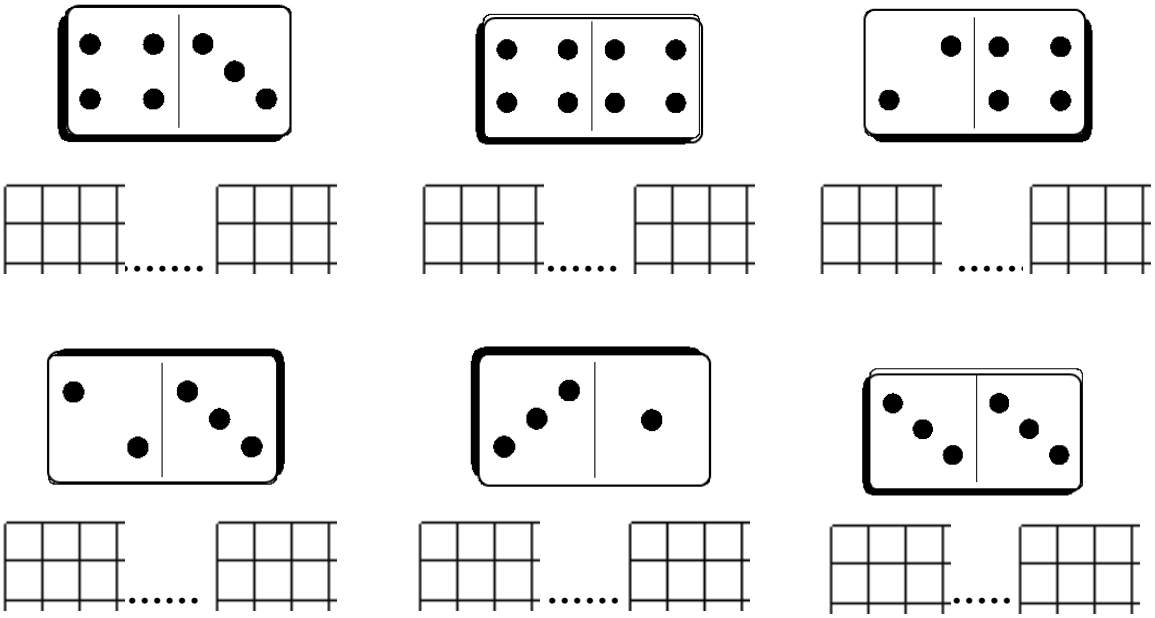

Policz kropki na kostkach domina. Zapisz ich liczbę w kratkach i wpisz właściwe znaki: <, >, =.

5. Policz jesienne dary. Uzupełnij liczby w kratkach.

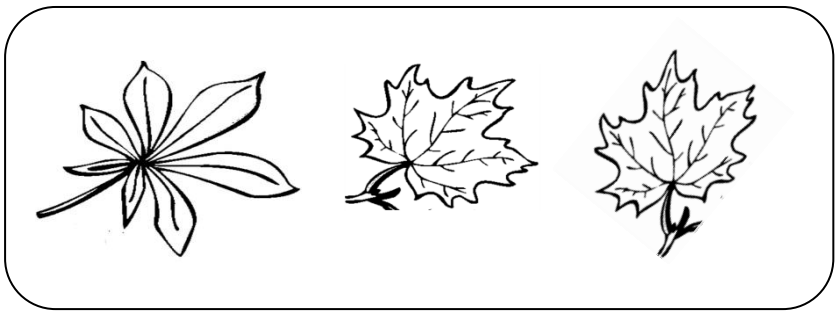

1 i 2 to

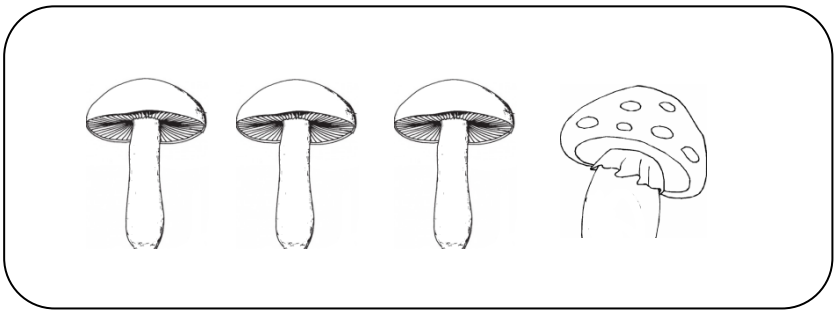

3 i 1 to

Sprawdzian 2 – edukacja matematyczna – rząd 2

……

1.

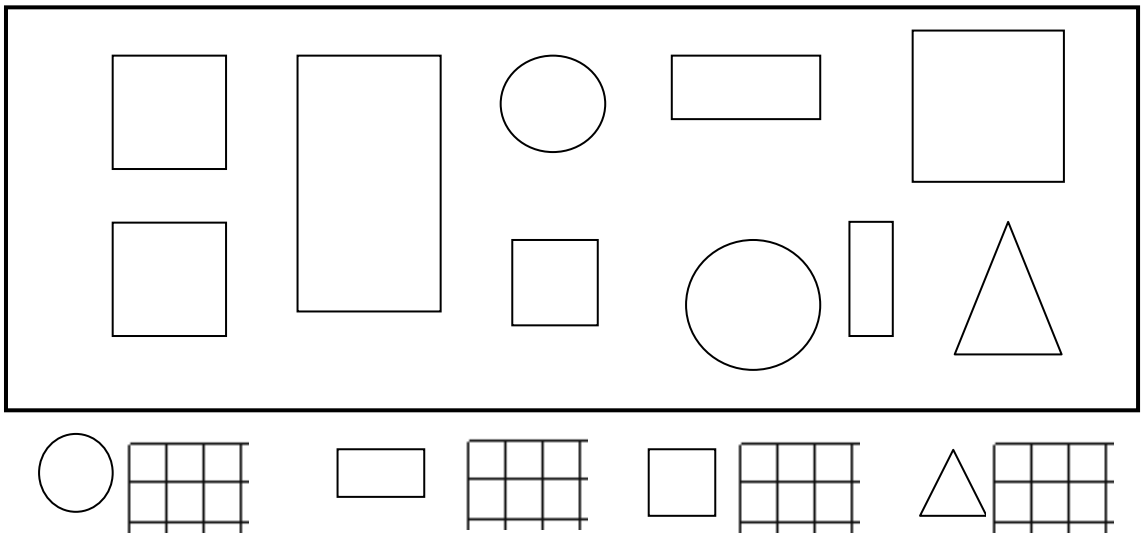

Policz figury geometryczne i wpisz odpowiednie liczby w kratkach.

2.

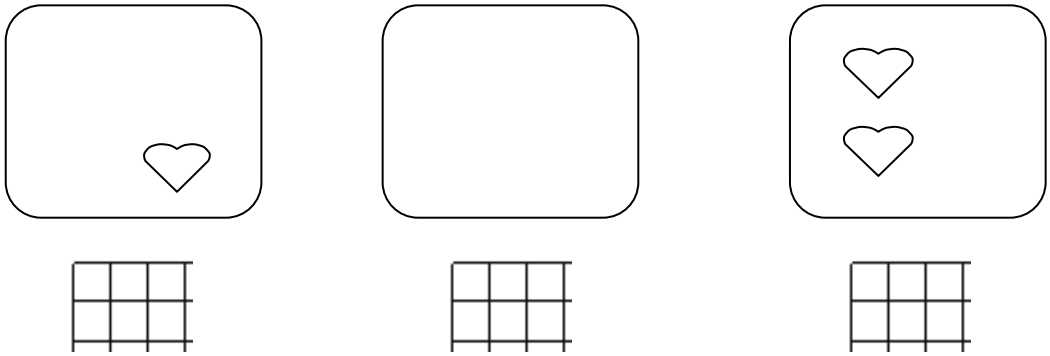

Dorysuj w każdej ramce 2 serca. Policz serca i wpisz liczby w ramkach.

3.

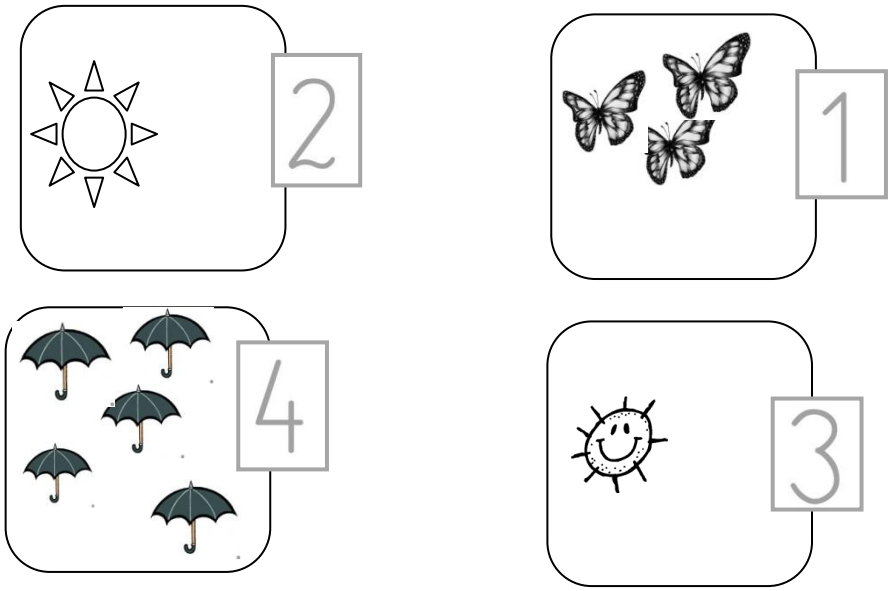

Dorysuj lub skreśl tyle elementów, aby było ich tyle, ile pokazują liczby.

4.

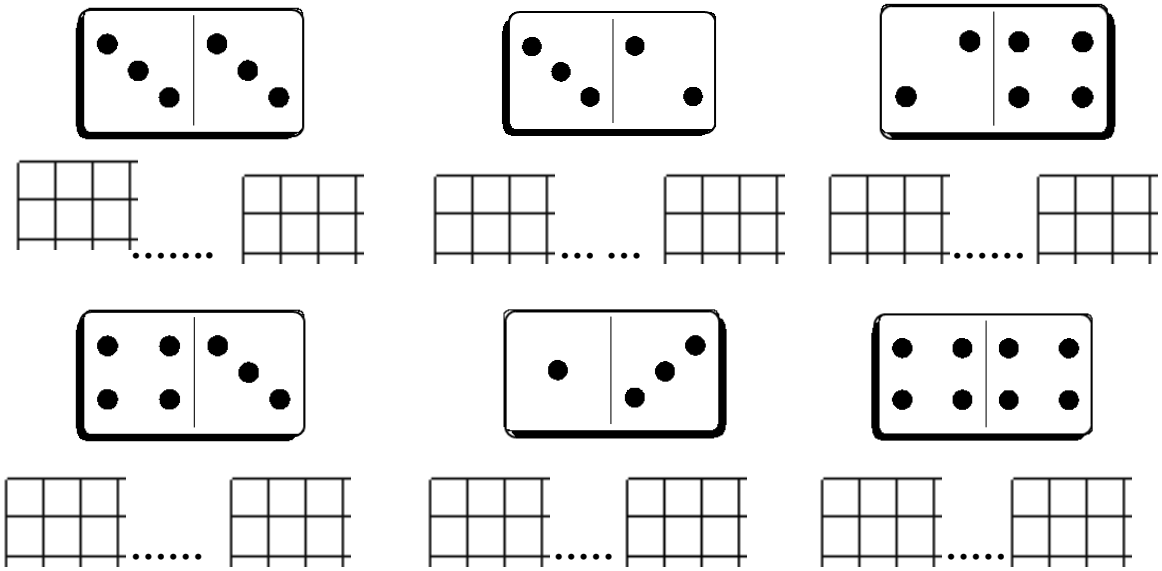

Policz kropki na kostkach domina. Zapisz ich liczbę w kratkach i wpisz właściwe znaki: **<, >, =.**

5. Policz jesienne dary. Uzupełnij liczby w kratkach.

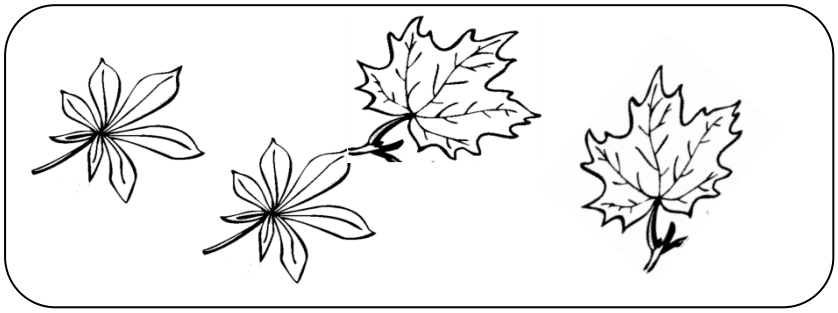

2 i 2 to

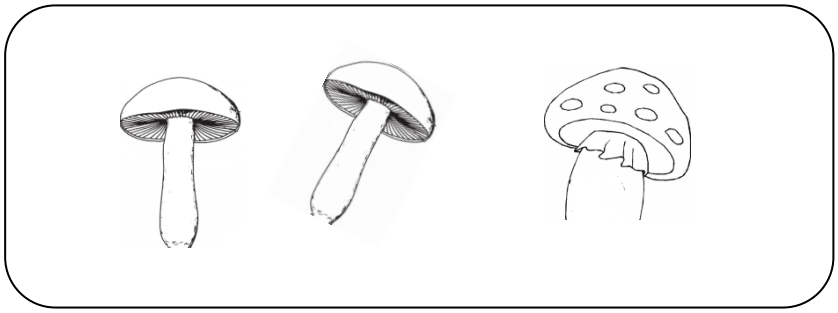

2 i 1 to